Christmas in Germany

The idea of bringing a tree inside the house and decorating it at Christmas time, began in Germany.

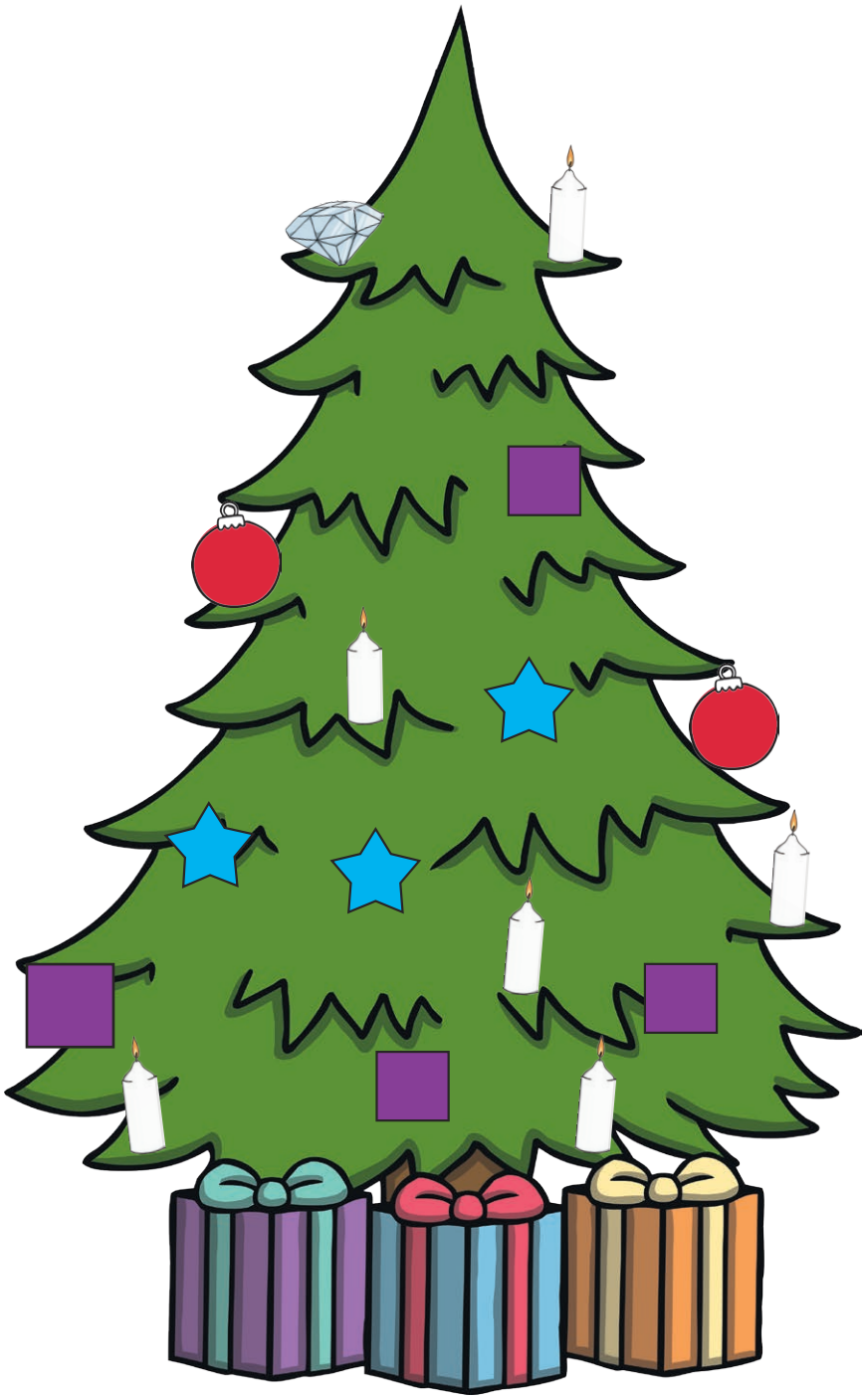

Here is a Christmas tree with lots of different decorations on it.

Count the decorations, record the amount of each type in the table, and then complete the bar chart. Answer the questions about the data.

Christmas in Germany

Decoration	Number

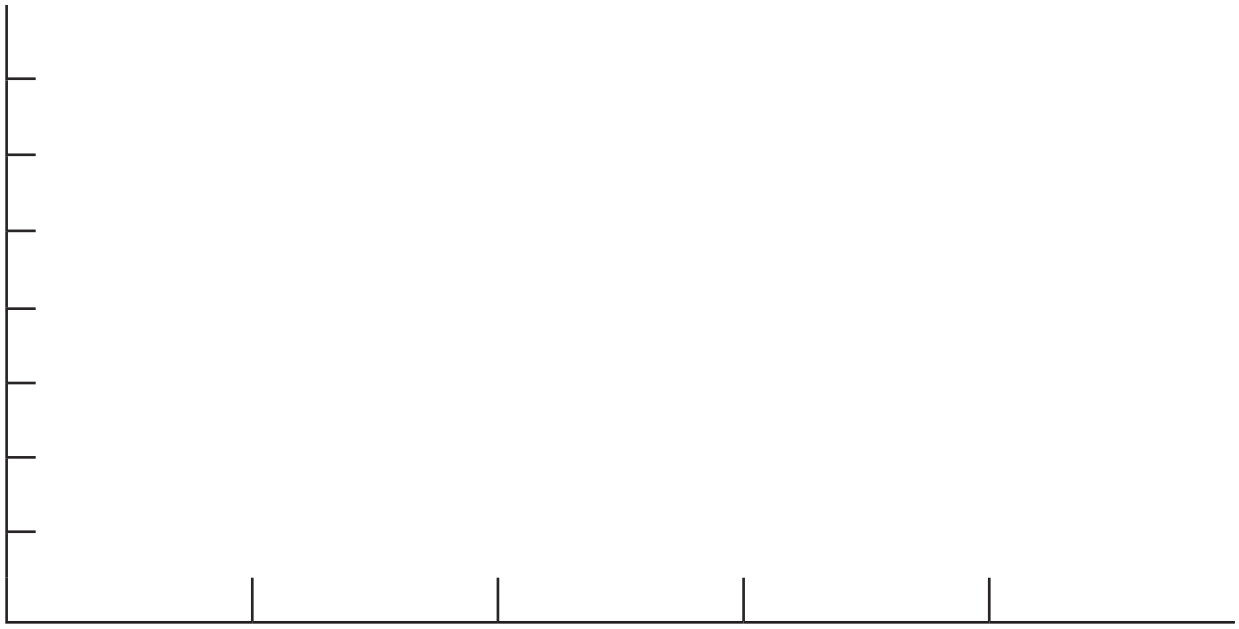

Use the information to draw the bar chart.

1. Which decoration is there the most of? _____
2. Which decoration is there the least of? _____
3. How many ★ and ■ are there altogether? _____
4. How many more 🕯 are there than ●? _____
5. Which decorations add up to 10? Draw your answer below.

Christmas in Germany Answers

1. Which decoration is there the most of? **Candles**
2. Which decoration is there the least of? **Diamonds**
3. How many ★ and ■ are there altogether? **7**
4. How many more 🕯 are there than ●? **4**
5. Which decorations add up to 10? Draw your answer.
   Candles and small purple squares.

Christmas in Germany

The idea of bringing a tree inside the house and decorating it at Christmas time, began in Germany.

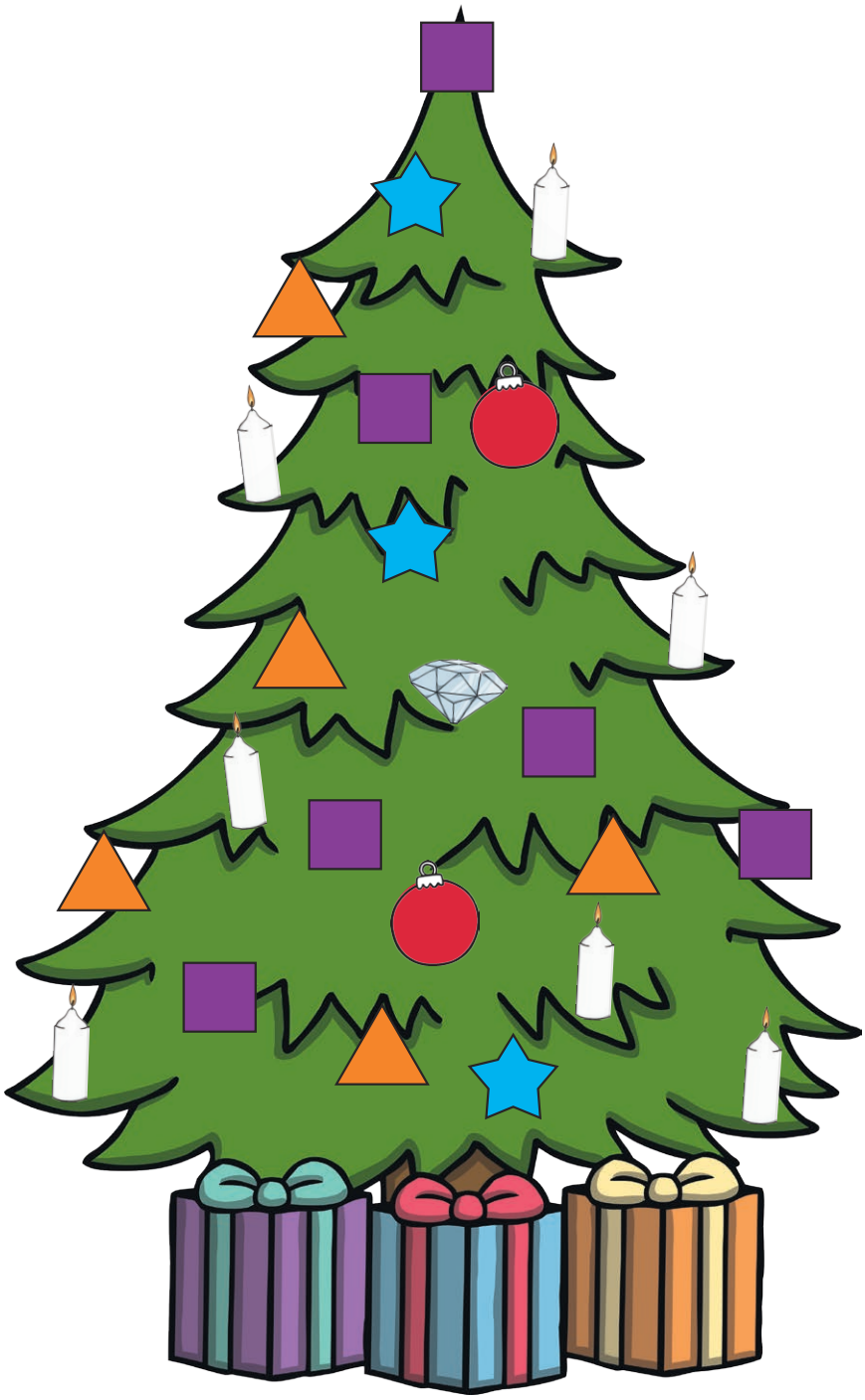

Here is a Christmas tree with lots of different decorations on it.

Count the decorations, record the amount of each type in the tally chart, and then complete the bar chart. Answer the questions about the data.

Christmas in Germany

Decoration	Number

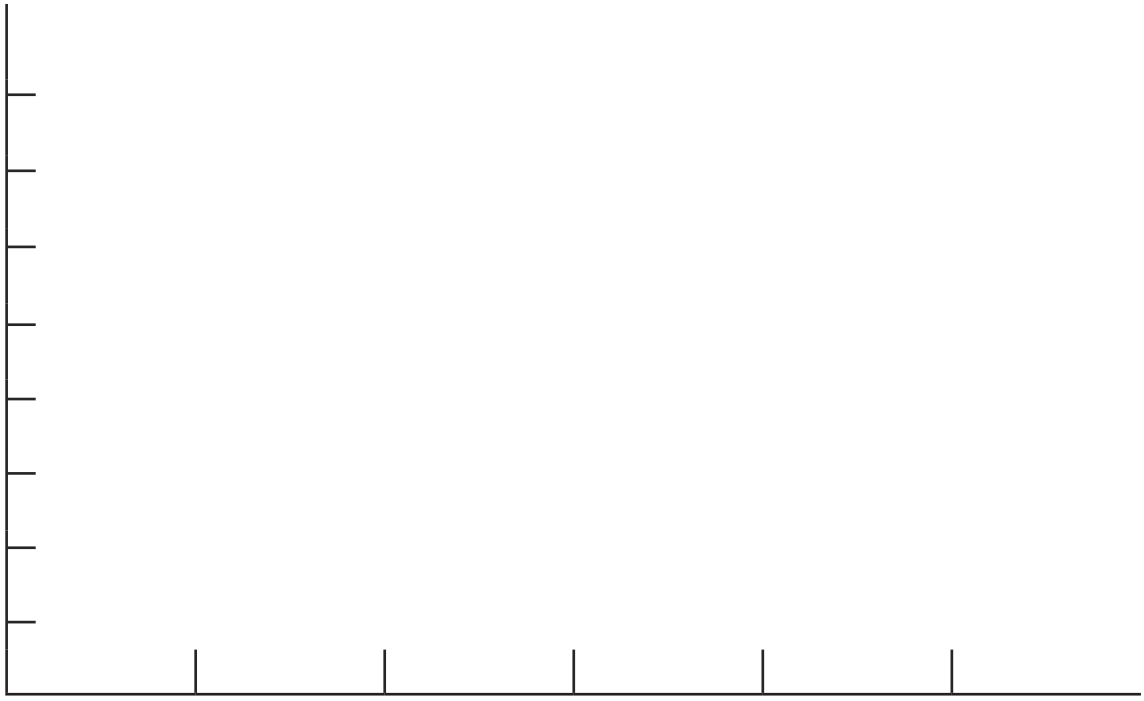

Use the information to draw the bar chart.

1. Which decoration is there the most of? _____
2. Which decoration is there the least of? _____
3. What is the difference in numbers between the most and the least? _____
4. How many blue stars and orange triangles are there altogether? _____
5. How many more candles are there than red baubles? _____
6. How many decorations are there on the tree? _____

Christmas in Germany Answers

1. Which decoration is there the most of? **Candles**
2. Which decoration is there the least of? **Diamonds**
3. What is the difference in numbers between the most and the least? **6**
4. How many blue stars and orange triangles are there altogether? **8**
5. How many more candles are there than red baubles? **5**
6. How many decorations are there on the tree? **24**

Christmas in Germany

The idea of bringing a tree inside the house and decorating it at Christmas time, began in Germany.

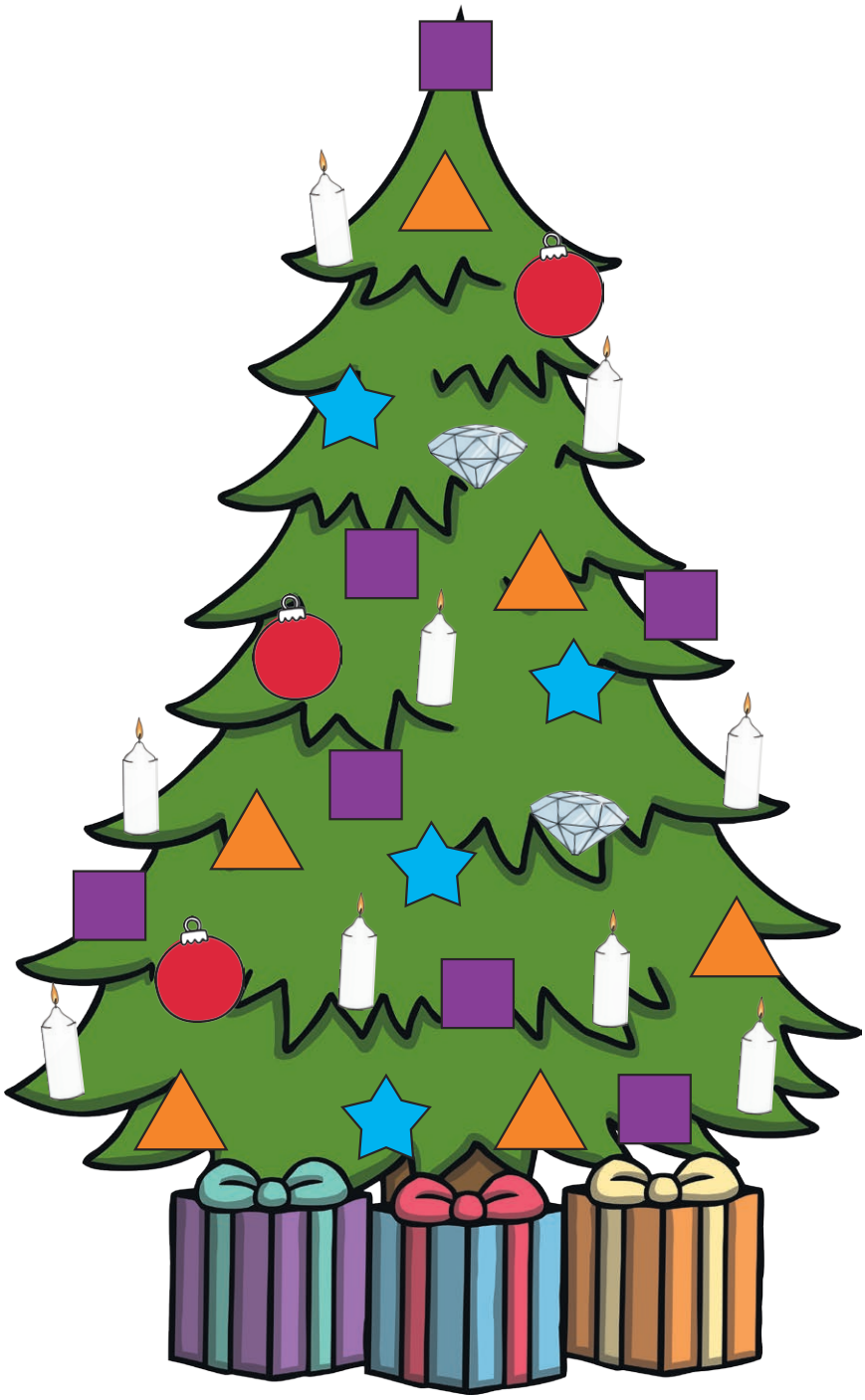

Here is a Christmas tree with lots of different decorations on it.

Count the decorations, record the amount of each type in the tally chart, and then complete the bar chart. Answer the questions about the data.

Christmas in Germany

Decoration	Number

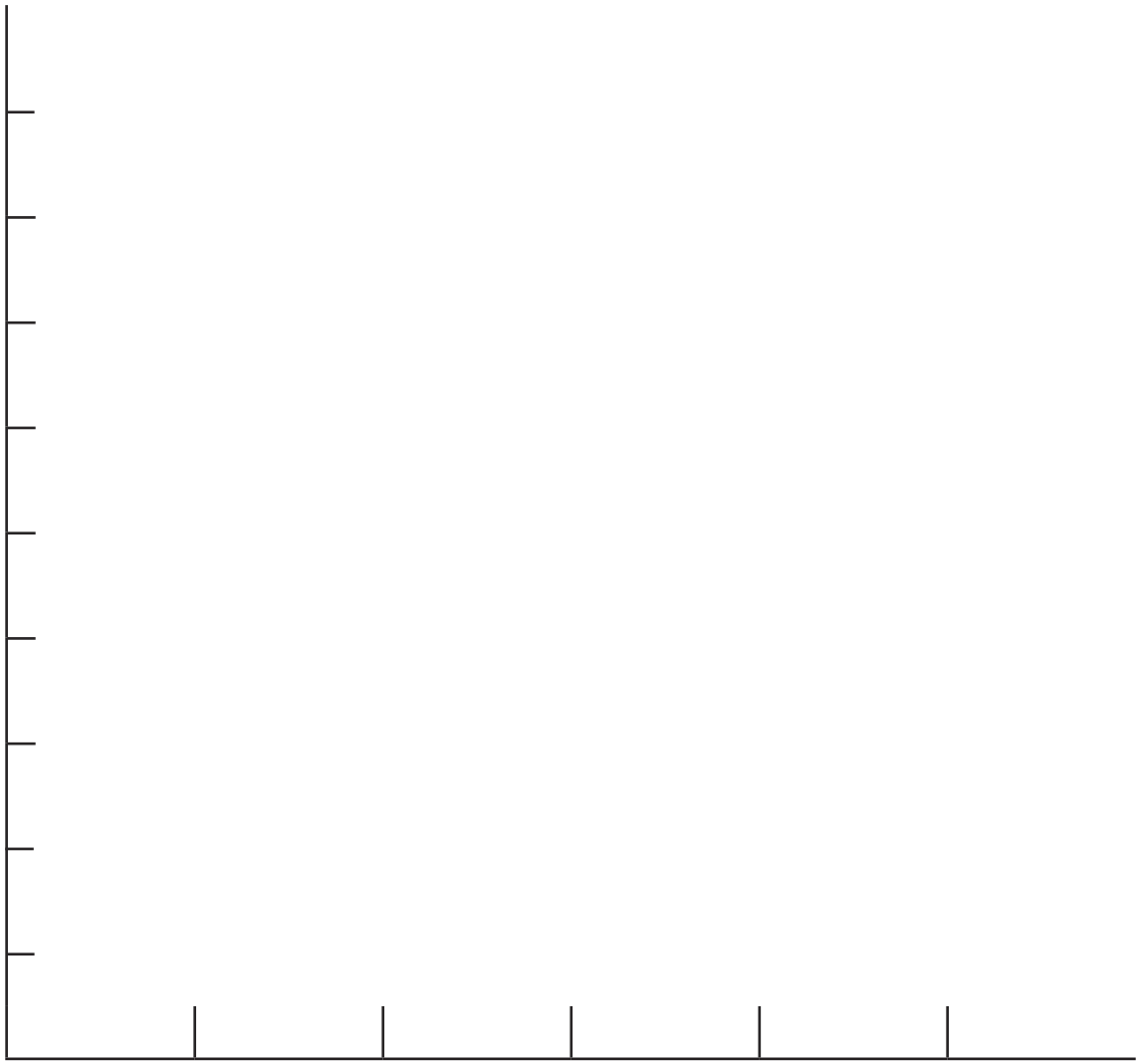

Use the information to draw the bar chart.

Christmas in Germany

1. Which decoration is there the most of? _____
2. Which decoration is there the least of? _____
3. How many decorations are there altogether? _____
4. How many more candles than blue stars are there? _____
5. What is the difference between the number of orange triangles and blue stars? _____
6. Which decorations, when added together, total 8? _____
7. How many candles and purple squares are there altogether? _____

Christmas in Germany Answers

1. Which decoration is there the most of? **Purple squares**
2. Which decoration is there the least of? **Diamonds**
3. How many decorations are there altogether? **31**
4. How many more candles than blue stars are there? **5**
5. What is the difference between the number of orange triangles and blue stars? **2**
6. Which decorations, when added together, total 8? **Diamonds and orange triangles.**
7. How many candles and purple squares are there altogether? **16**