Area: the amount of space inside a shape

Example:

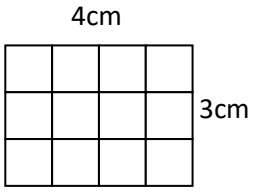

4cm x 3cm = 12cm^2

1. Find the area of the following rectangles:

a)

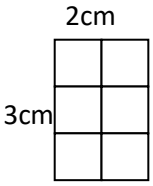

b)

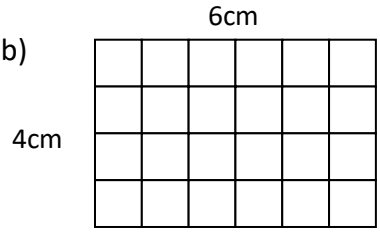

c)

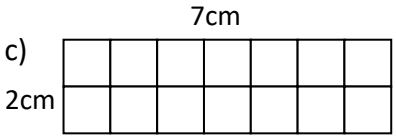

d)

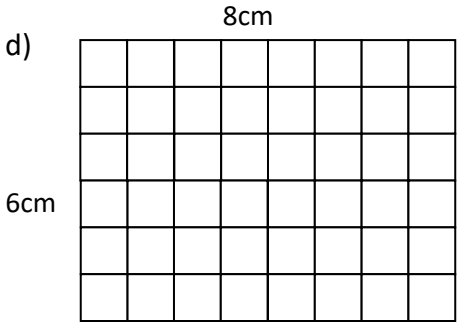

e)

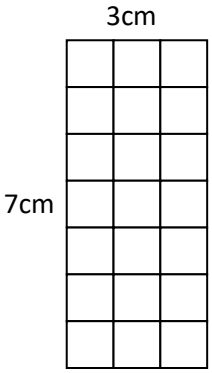

2. Find the perimeter and area of the following rectangles:

a)

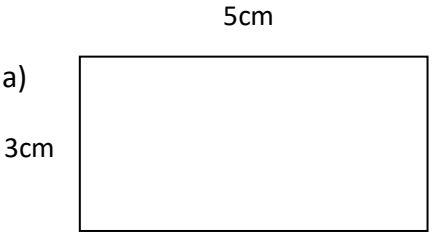

b)

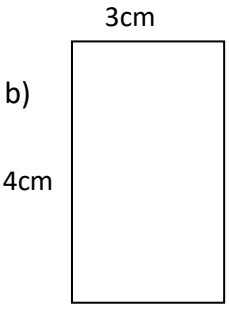

c)

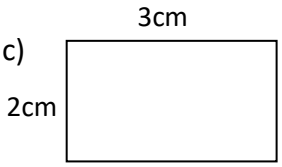

d)

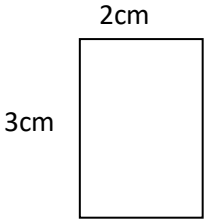

e)

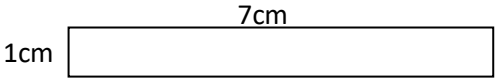

f)

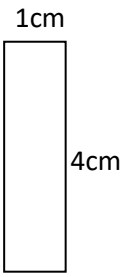