

Q3.

Hassan scores 40 out of 80 in a test.


Kate scores 40% in the same test.

Who has the higher score?

Circle **Hassan** or **Kate**.

Hassan / Kate

Explain how you know.

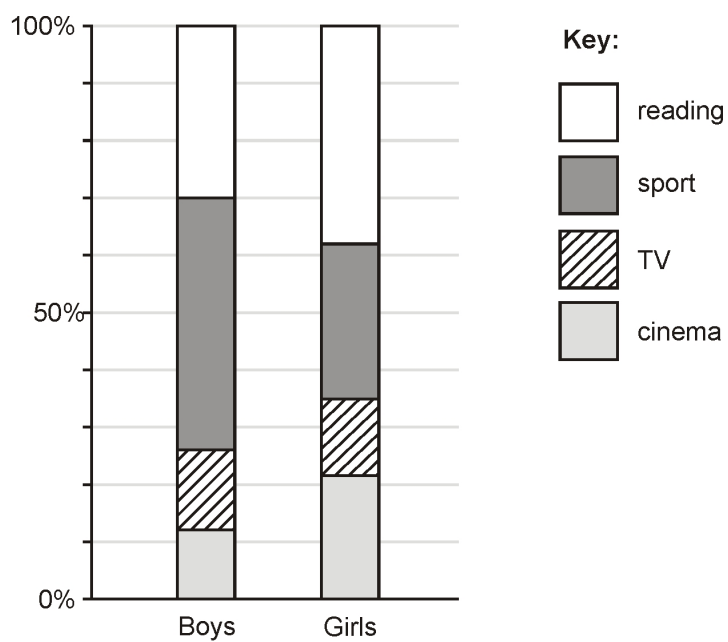


1 mark

Q4.

Alfie asks some boys and girls about their favourite hobby.

He shows the results on a graph.



The graph shows that **44%** of boys chose sport.

Estimate the percentage of **girls** who chose sport.

%

1 mark

120 boys chose reading.


Estimate the **number** of boys who chose **cinema**.

boys

1 mark

Q5.

If you know **40%** of a number, explain how you could work out the original number.



1 mark